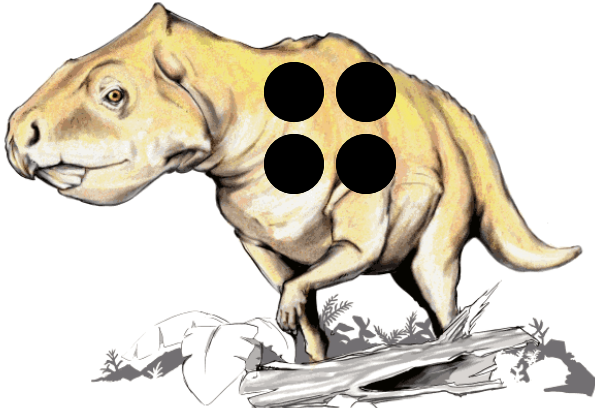





Name \_\_\_\_\_


Count the dots on each dinosaur.  
Circle the correct number of dots.




3 4 5




2 3 4




1 2 3



3 4 5



4 5 6



1 2 3