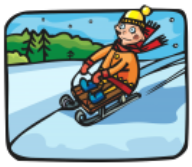

Name _____

Count and circle the number of pictures in each box.

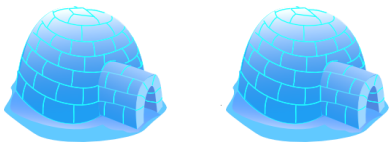

1 2

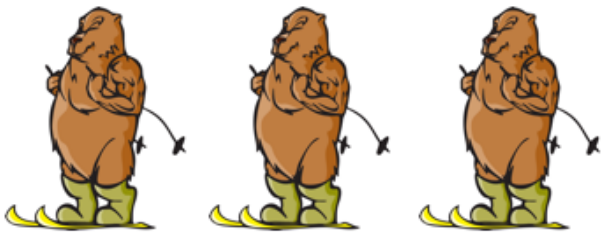

3 4

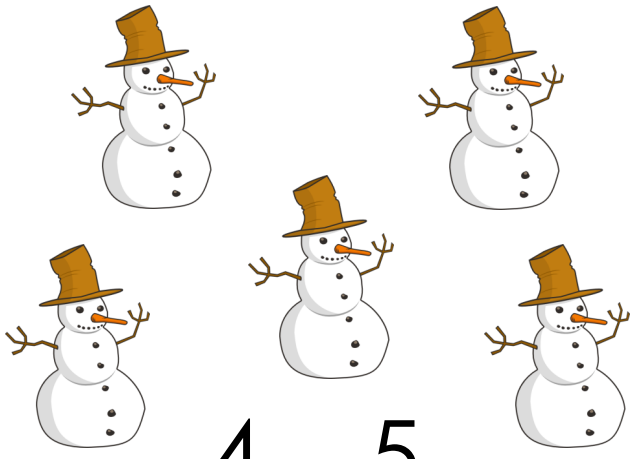

4 5

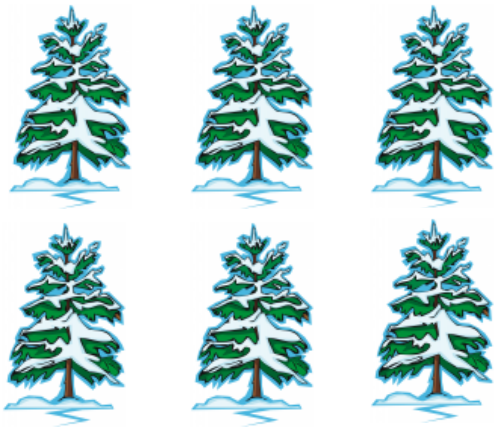

6 7

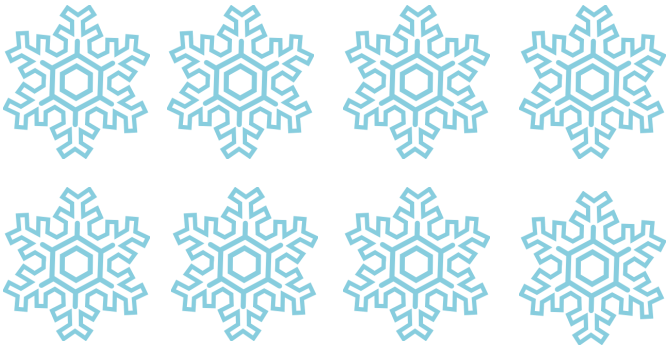

8 9

PreschoolPalace.org